The University of the State of New York

REGENTS HIGH SCHOOL EXAMINATION

LIVING ENVIRONMENT

Tuesday, January 26, 2010 — 9:15 a.m. to 12:15 p.m., only

Student Name _____

School Name _____

Print your name and the name of your school on the lines above. Then turn to the last page of this booklet, which is the answer sheet for Part A and Part B–1. Fold the last page along the perforations and, slowly and carefully, tear off the answer sheet. Then fill in the heading of your answer sheet.

You are to answer all questions in all parts of this examination. Write your answers to the Part A and Part B–1 multiple-choice questions on the separate answer sheet. Write your answers for the questions in Parts B–2, C, and D directly in this examination booklet. All answers should be written in pen, except for graphs and drawings, which should be done in pencil. You may use scrap paper to work out the answers to the questions, but be sure to record all your answers on the answer sheet and in this examination booklet.

When you have completed the examination, you must sign the statement printed on your separate answer sheet, indicating that you had no unlawful knowledge of the questions or answers prior to the examination and that you have neither given nor received assistance in answering any of the questions during the examination. Your answer sheet cannot be accepted if you fail to sign this declaration.

Notice...

A four-function or scientific calculator must be made available for you to use while taking this examination.

The use of any communications device is strictly prohibited when taking this examination. If you use any communications device, no matter how briefly, your examination will be invalidated and no score will be calculated for you.

DO NOT OPEN THIS EXAMINATION BOOKLET UNTIL THE SIGNAL IS GIVEN.

Part A

Answer all questions in this part. [30]

Directions (1–30): For *each* statement or question, write on your separate answer sheet the *number* of the word or expression that, of those given, best completes the statement or answers the question.

1 Which type of organism can obtain energy directly from any of the other organisms in an ecosystem?

(1) herbivore (3) producer
(2) decomposer (4) carnivore

2 Which structures are listed in order from the least complex to the most complex?

(1) plant cell, leaf, chloroplast, rose bush
(2) chloroplast, plant cell, leaf, rose bush
(3) chloroplast, leaf, plant cell, rose bush
(4) rose bush, leaf, plant cell, chloroplast

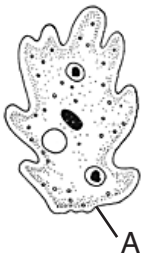

3 The ameba represented in the diagram below is a single-celled organism.

Which two processes are most closely associated with structure *A*?

(1) insertion and deletion
(2) nervous regulation and circulation
(3) active transport and diffusion
(4) replication and photosynthesis

4 The virus that causes bird flu can attach to the cells of the lower part of the respiratory system in humans, but not to the cells of the upper part of the respiratory system. The most likely reason for this is that these two groups of cells have different

(1) DNA codes in their nuclei
(2) enzymes in their mitochondria
(3) amounts of water in their cytoplasm
(4) receptor molecules on their membranes

5 A piece of refrigerated, cooked meat will remain safe to eat for a longer period of time than a refrigerated piece of raw meat of similar size. Which statement is a valid inference based on this information?

(1) Cooking meat kills many bacteria and fungi.
(2) Cool temperatures stimulate the growth of microbes on raw meat.
(3) Raw meat cannot be preserved.
(4) Cooked meat contains antibodies that destroy decomposers.

6 Some bloodsucking insects insert their mouthparts directly into a blood vessel and withdraw blood. Other bloodsucking insects have mouthparts that cut through the skin and blood vessels and produce a small pool of blood from which they feed. Both mouthpart types are specialized for

(1) autotrophic nutrition
(2) heterotrophic nutrition
(3) regulation
(4) excretion

7 If the ribosomes of a cell were destroyed, what effect would this most likely have on the cell?

(1) It would stimulate mitotic cell division.
(2) The cell would be unable to synthesize proteins.
(3) Development of abnormal hereditary features would occur in the cell.
(4) Increased protein absorption would occur through the cell membrane.

8 Which substances play an important role in communication between cells in a multicellular organism by acting as chemical messengers?

(1) fats (3) minerals
(2) antibiotics (4) hormones

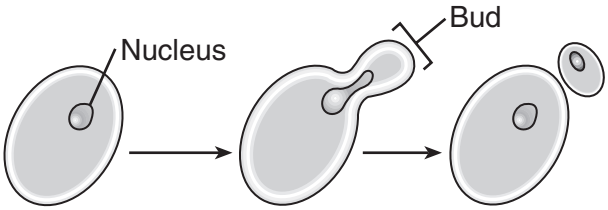

9 The diagram below illustrates asexual reproduction in yeast.

Yeast produce offspring that usually have

(1) genes that are different from those of the parent
(2) genes that are identical to those of the parent
(3) half of the genetic information of the parent
(4) organelles that are not found in the parent

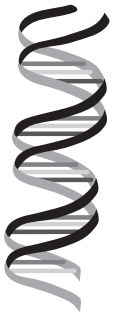

10 The molecule represented below is found in living things.

Which statement describes one characteristic of this molecule?

(1) It is the template for the replication of genetic information.
(2) Organic catalysts are made up of these molecules.
(3) It is different in each cell of an organism.
(4) Cell membranes contain many of these molecules.

11 Which reproductive pattern would be associated with a species that is most likely to undergo rapid evolutionary change?

(1) asexual reproduction with a short reproductive cycle
(2) sexual reproduction with a short reproductive cycle
(3) asexual reproduction with a long reproductive cycle
(4) sexual reproduction with a long reproductive cycle

12 If a gene is inserted into the DNA of a bacterial cell, every cell produced by that cell will have

(1) DNA that is different from that of the other cells produced
(2) a 50% chance of having a copy of the inserted gene
(3) a copy of the inserted gene
(4) a new type of DNA base

13 The shape of a protein is most directly determined by the

(1) amount of energy available for synthesis of the protein
(2) kind and sequence of amino acids in the protein
(3) type and number of DNA molecules in a cell
(4) mistakes made when the DNA is copied

14 Researchers have found that formaldehyde and asbestos can alter DNA base sequences. Based on this research, the use of these chemicals has been greatly reduced because they

(1) may act as fertilizers, increasing the growth of algae in ponds
(2) have been replaced by more toxic compounds
(3) are capable of causing mutations in humans
(4) interfere with the production of antibiotics by white blood cells

15 When the adaptive characteristics of a species are insufficient to allow its survival, that species is likely to

(1) mate with other species
(2) produce a beneficial mutation
(3) form a fossil
(4) become extinct

16 If a chemical that interrupts cell division is added to a culture of human liver tissue, which process would stop?

(1) meiosis
(2) mitosis
(3) breakdown of glucose
(4) diffusion of nutrients

17 Sexual reproduction involves the processes listed below.

Processes

A. Differentiation

B. Fertilization

C. Gamete production

D. Mitosis

Which sequence represents the order in which these processes occur?

(1) $A \rightarrow B \rightarrow C \rightarrow D$
(2) $B \rightarrow A \rightarrow C \rightarrow D$
(3) $C \rightarrow B \rightarrow D \rightarrow A$
(4) $D \rightarrow B \rightarrow C \rightarrow A$

18 A dogfish shark contains 24 chromosomes in each of its muscle cells. How many chromosomes are normally found in each of its gametes?

(1) 6
(2) 12
(3) 24
(4) 48

19 Which structure is correctly paired with its function?

(1) testis — produces nutrients for the offspring
(2) placenta — allows nutrients to diffuse from the mother to the embryo
(3) uterus — produces testosterone used in egg production
(4) ovary — provides a place for the internal development of the embryo

20 The maintenance of homeostasis in the body is most directly related to

(1) cellular communication
(2) cycling of energy
(3) aging of the organism
(4) recombination of chromosomes

21 Abiotic factors that affect the growth of grass in a lawn include

(1) bacteria and soil
(2) earthworms and nutrients
(3) moisture and minerals
(4) fertilizer and decomposers

22 Which statement best describes the flow of energy and the movement of chemical compounds in an ecosystem?

(1) Energy flows into living organisms and remains there, while chemical compounds are transferred from organism to organism.
(2) Chemical compounds flow in one direction in a food chain and energy is produced.
(3) Energy is transferred from organism to organism in a food chain and chemical compounds are recycled.
(4) Energy flows out of living organisms and is lost, while chemical compounds remain permanently inside organisms.

23 The carrying capacity for herbivores in a habitat is most directly affected by the availability of

(1) heat energy released by carnivores
(2) carbon dioxide in the atmosphere
(3) photosynthetic organisms
(4) decomposers in the soil

24 One advantage of biodiversity in an ecosystem is that it

(1) guarantees that the largest organisms will dominate the area
(2) ensures a large amount of identical genetic material
(3) develops relationships between organisms that are always positive over long periods of time
(4) increases the chance that some organisms will survive a major change in the environment

25 In 1960, an invasive species of fish was introduced into the stable ecosystem of a river. Since then, the population of a native fish species has declined. This situation is an example of an

(1) ecosystem that has recovered
(2) ecosystem altered through the activities of an organism
(3) environmental impact caused by physical factors
(4) ecological niche without competition

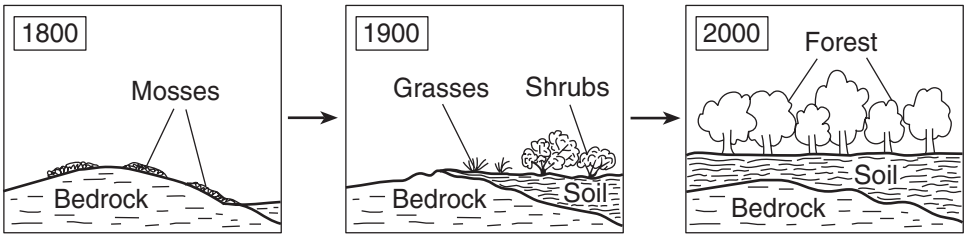

26 The diagram below represents a process that occurs in nature.

This diagram can be used to illustrate the

(1) effects of reduced competition between different types of plant life
(2) effect of human intervention on a stable ecosystem
(3) ecological succession from bare rock to stable ecosystem
(4) evolution of mosses to trees over 200 years

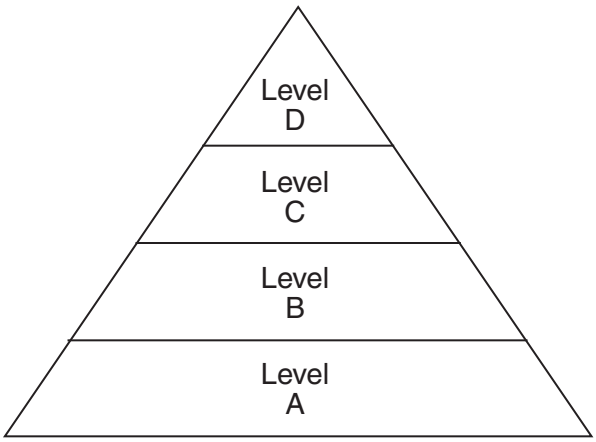

27 An energy pyramid is represented below.

The energy for use by organisms in level *A* originally comes from

(1) producers
(2) the Sun
(3) level *B*
(4) level *D*

28 Which human activity would most likely deplete finite resources?

(1) use of natural enemies to eliminate insect pests
(2) development of wildlife refuges
(3) governmental restriction of industrial pollution
(4) uncontrolled population growth

29 The Audubon Society recently released a study that showed that the populations of some bird species have decreased in number by as much as 50% since 1966. The study eliminated food and water shortages and natural cycles as causes for the decrease. Which factor might have contributed to this decline?

(1) overproduction of bird offspring
(2) destruction of natural habitats
(3) fewer predators
(4) an energy-rich diet

30 The increasing demands for fossil fuels has led government and businesses to consider several possibilities to solve the energy crisis. Which solution will reduce the impact of this crisis on the environment and future generations?

(1) increase the number of drilling sites for crude oil in North America
(2) build more power plants away from population centers
(3) limit the number of people in each vehicle
(4) develop alternative fuel sources that can be produced from renewable resources

---

Part B–1

Answer all questions in this part. [12]

Directions (31–42): For *each* statement or question, write on the separate answer sheet the *number* of the word or expression that, of those given, best completes the statement or answers the question.

31 Conclusions based on an experiment are most likely to be accepted when

(1) they are consistent with experimental data and observations
(2) they are derived from investigations having many experimental variables
(3) scientists agree that only one hypothesis has been tested
(4) hypotheses are based on one experimental design

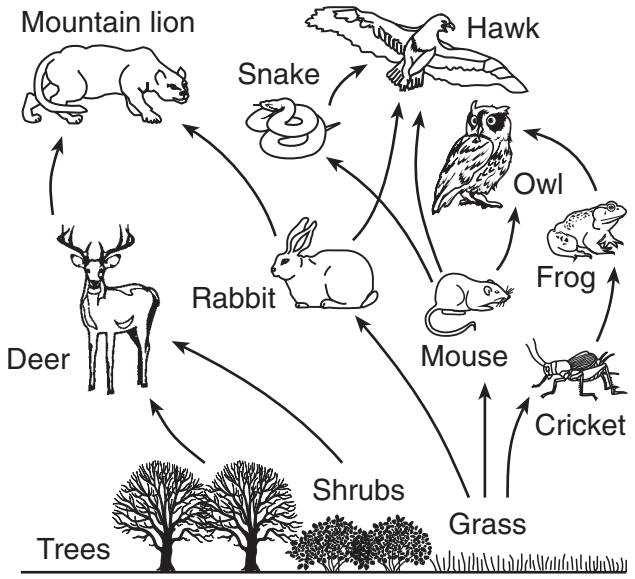

32 A food web is represented below.

A continuous *decrease* in the size of the rabbit population would most likely cause a *decrease* in which other population?

(1) frog
(2) cricket
(3) grass
(4) mountain lion

33 Maple trees and tulips are classified as autotrophs because they both

(1) produce gametes by the process of mitosis
(2) produce carbon dioxide and water as metabolic wastes
(3) are able to obtain complex organic materials from the environment
(4) are able to synthesize organic molecules from inorganic raw materials

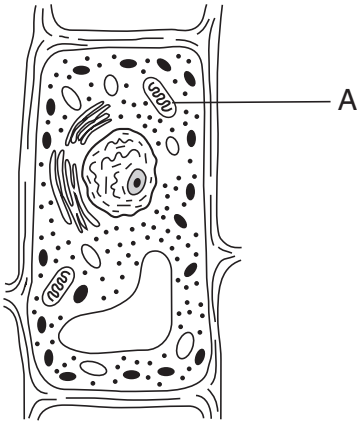

34 The diagram below represents a plant cell.

Which process takes place in structure *A*?

(1) cellular respiration
(2) heterotrophic nutrition
(3) digestion of fats
(4) protein synthesis

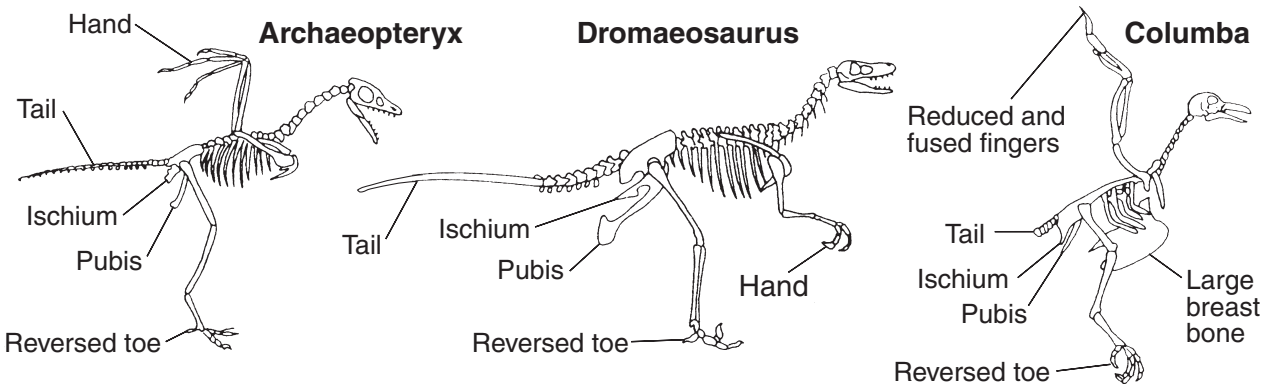

35 The remains of three organisms are shown below.

A study of these remains would indicate that these organisms have

(1) identical food preferences
(2) identical body sizes
(3) structural similarities
(4) habitat similarities

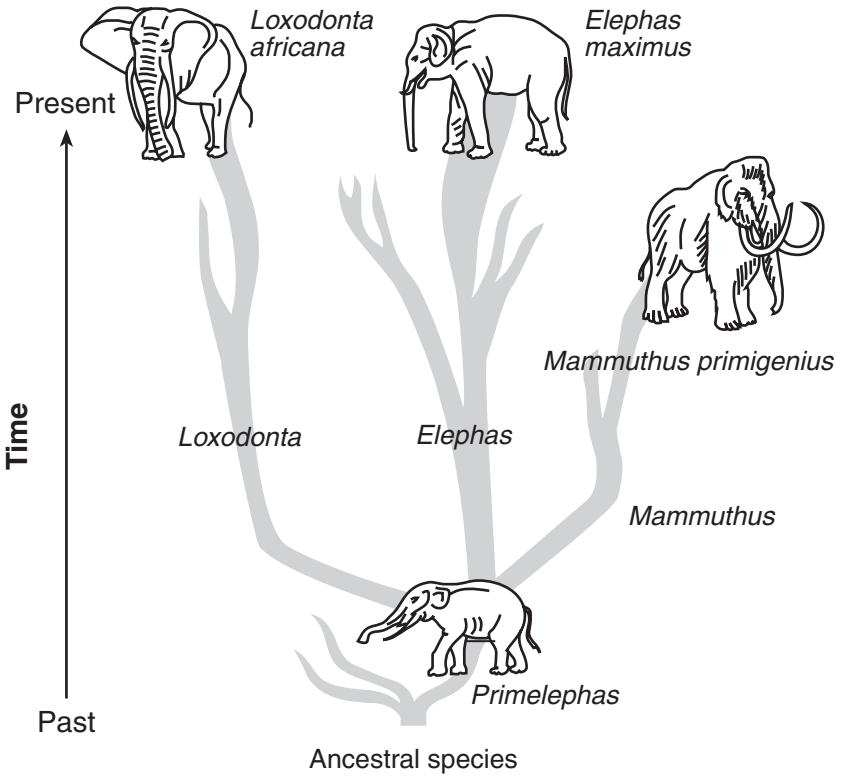

36 One possible pathway for the evolution of elephants is represented in the diagram below.

Which statement concerning this pattern of evolution is correct?

(1) Evolution always results in favorable traits.
(2) Evolution does not always result in a species that will survive to present time.
(3) Evolution leads to less complex organisms.
(4) Evolution results in the same changes in all species.

Base your answers to questions 37 and 38 on the information below and on your knowledge of biology.

Organisms living in a bog environment must be able to tolerate nitrogen-poor, acidic conditions. Bog plants such as the Venus flytrap and sundew are able to obtain their nitrogen by attracting and consuming insects. These plants produce chemicals that break down the insects into usable compounds.

37 The chemicals present in the plants that break down the insects are most likely

(1) fats
(2) hormones
(3) enzymes
(4) carbohydrates

38 Which compounds present in insects are composed of the amino acids that provide the Venus flytrap and sundew with much of their nitrogen?

(1) proteins
(2) sugars
(3) carbohydrates
(4) fats

---

39 The amounts of all the organisms present in four different aquariums are shown below. Which aquarium would be the most stable?

Organism	Amount
aquatic plants	300 g
fish that eat plants	30 g
fish that eat fish	3 g
bacteria	.001 g

(1)

Organism	Amount
aquatic plants	.1 g
fish that eat plants	3 g
fish that eat fish	30 g

(3)

Organism	Amount
aquatic plants	.1 g
fish that eat plants	3 g
fish that eat fish	30 g
bacteria	300 g

(2)

Organism	Amount
aquatic plants	300 g
fish that eat plants	30 g
fish that eat fish	3 g

(4)

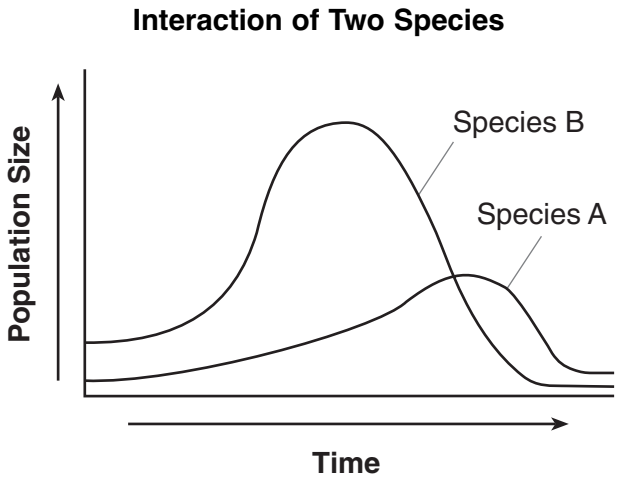

40 The graph below shows changes in the populations of two species that interact only with each other over a period of time.

Which statement best describes these two species?

(1) Species *A* is a producer and species *B* is its consumer.
(2) Species *A* is a host and species *B* is its parasite.
(3) Species *A* is a predator and species *B* is its prey.
(4) Species *A* is a scavenger and species *B* is its decomposer.

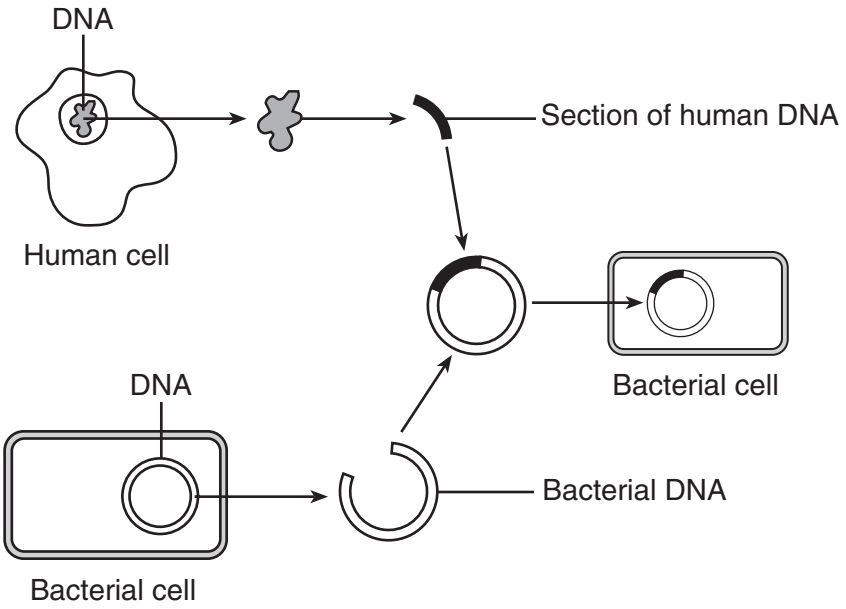

41 The diagram below represents one technique used in biotechnology.

The organic compound used to cut the bacterial DNA so that the human DNA could be inserted is a

(1) molecular base
(2) carbohydrate
(3) specific enzyme
(4) hormone

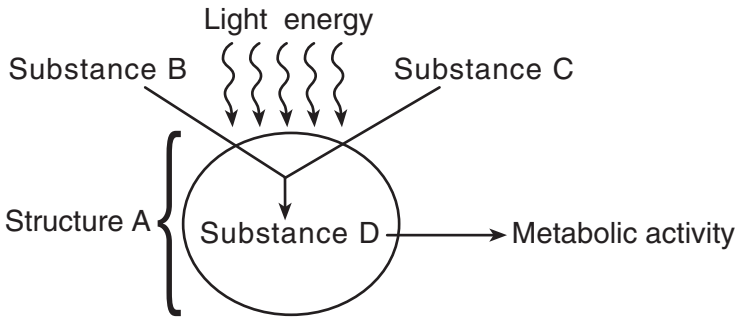

42 The diagram below represents a process that occurs in a structure of a specialized cell.

Which row in the chart correctly identifies the letters in the diagram?

Row	A	B	C	D
(1)	ribosome	oxygen	carbon dioxide	water
(2)	mitochondrion	water	oxygen	protein
(3)	nucleus	nitrogen	carbon	starch
(4)	chloroplast	carbon dioxide	water	glucose

Part B–2

Answer all questions in this part. [13]

Directions (43–55): For those questions that are followed by four choices, circle the *number* preceding the choice that, of those given, best completes the statement or answers the question. For all other questions in this part, follow the directions given in the question and record your answers in the spaces provided.

For Teacher Use Only

Base your answers to questions 43 through 45 on the passage below and on your knowledge of biology.

> A normally healthy 35-year-old woman was found to have a severe intestinal infection usually seen in much older and sicker patients in hospitals. Because of so many cases like hers, some doctors became alarmed that the organism responsible could spread rapidly and cause unusually severe illnesses and some deaths. Scientists suspect that the cause is a mutated form of an organism that has a resistance to some of the most common treatments.

43 Since it is difficult to cure an infection caused by this organism, it might be easier to prevent these infections by using a vaccine. Identify the specific material a vaccine would have to contain to prevent future infections. [1]

_____ 43 ☐

44 Explain how this vaccine would prevent future infections. [1]

_____

_____ 44 ☐

45 The mutated form of this type of organism could result from a change in a molecule within one member of the original population. Identify the molecule. [1]

_____ 45 ☐

Base your answers to questions 46 through 49 on the information below and on your knowledge of biology.

For Teacher Use Only

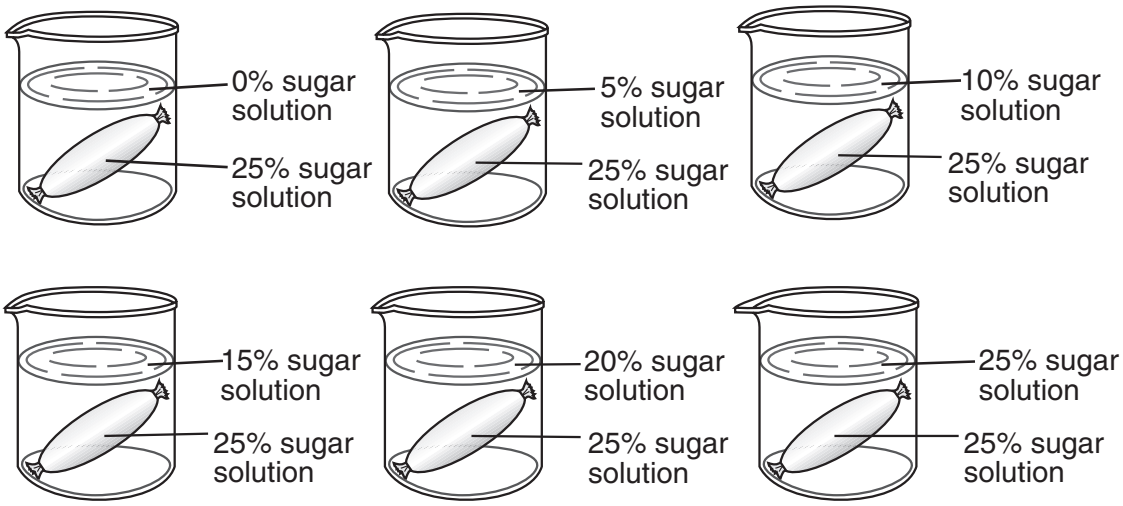

The masses of six sections of dialysis tubing, each containing 20 mL of a 25% sugar solution, were recorded. They were then placed in beakers each containing 100-mL solutions of varying sugar concentrations, as shown in the diagrams below.

The sections of tubing remained in the beakers for 30 minutes. They were then removed and the outside of each section of tubing was blotted dry. Following this, the mass of each section of tubing was measured again. The mass change of each section of tubing in the different sugar solutions is indicated in the data table below.

Mass Change of Dialysis Tubing Sections in Different Sugar Solutions

Sugar Concentration in the Beaker (%)	**Mass Change of the Tubing** (g)
0	5.1
5	4.7
10	4.4
15	2.5
20	1.4
25	0.0

Directions (46 and 47): Using the information in the data table, construct a line graph on the grid, following the directions below.

For Teacher Use Only

46 Mark an appropriate scale on each axis. [1]

47 Plot the data on the grid. Surround each point with a small circle and connect the points. [1]

Example: 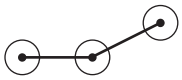

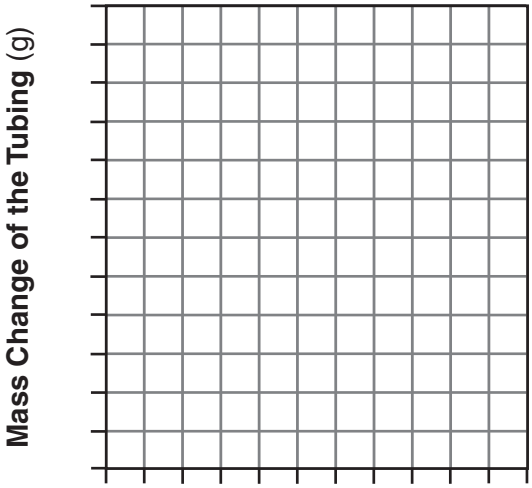

Mass Change of Dialysis Tubing Sections in Different Sugar Solutions

46 ☐

47 ☐

48 If another dialysis tube containing a 25% sugar solution were placed in a beaker containing a 12% sugar solution for 30 minutes, the change in the mass of the tubing would most likely be closest to

(1) 1.2 g

(2) 1.9 g

(3) 2.6 g

(4) 3.8 g

48 ☐

49 Identify the process responsible for the change in mass of the dialysis tubing in the beakers. [1]

_____

_____

49 ☐

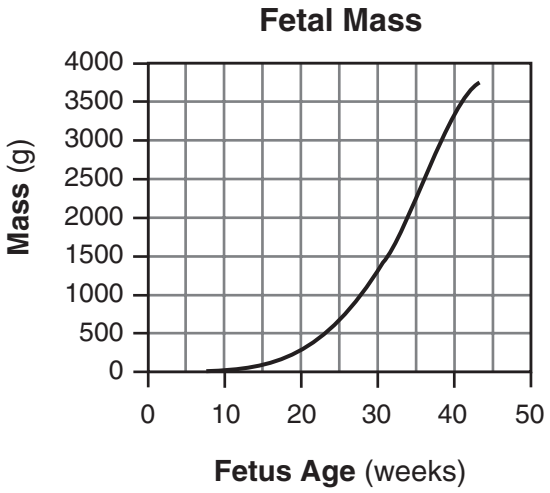

Base your answers to questions 50 and 51 on the graph below and on your knowledge of biology. The graph represents changes in the mass of a fetus from week 8 to its birth at week 43.

50 Identify *one* factor that could cause a fetus to grow at a slower rate than that shown in the graph. [1]

_____

51 During which five-week period did the fetal mass increase at the greatest rate?

(1) weeks 10–15

(2) weeks 15–20

(3) weeks 25–30

(4) weeks 30–35

_____

For Teacher Use Only

50 ☐

51 ☐

Base your answers to questions 52 and 53 on the information below and on your knowledge of biology.

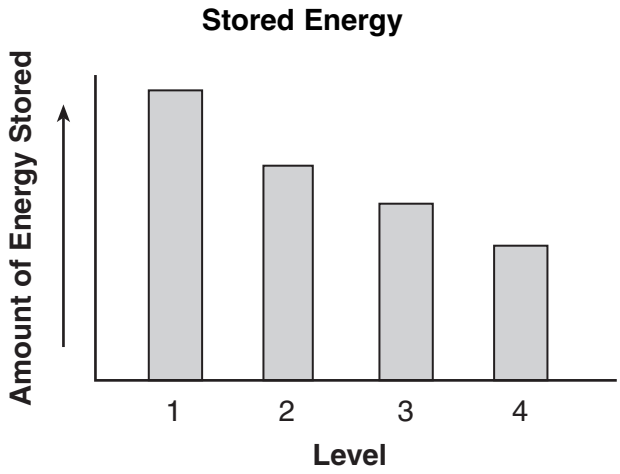

The graph below represents the amount of energy stored in each level of an energy pyramid.

52 Which level most likely represents the autotrophs in the energy pyramid? Support your answer. [1]

_____

_____

53 State *one* reason why the amount of energy in level 3 is greater than that in level 4. [1]

_____

_____

For Teacher Use Only

52 ☐

53 ☐

54 Rabbits introduced into Australia over 100 years ago have become serious pests to farmers. Rabbit populations increased so drastically that they displaced many native species of herbivores. State *one* possible reason why the rabbit population was able to displace the native species. [1]

For Teacher Use Only

54

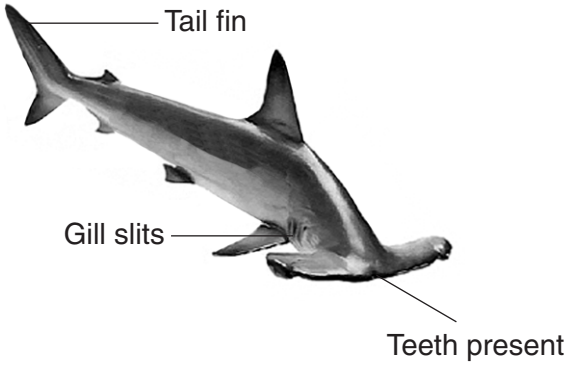

55 A dichotomous key is shown below.

Dichotomous Key

1. a. tail fins are horizontal……..go to 2
   b. tail fins are vertical……go to 3

2. a. has teeth or tusk……go to 4
   b. has no teeth……..***Balaena mysticetus***

3. a. has gill slits behind mouth……go to 5
   b. has no gill slits……...***Lepidosiren paradoxa***

4. a. black with white underside……***Orcinus orca***
   b. tusk, gray with dark spots……..…...***Monodon monoceros***

5. a. head is hammer shaped……....***Sphyrna mokarran***
   b. tail fins are half the body length……***Alopias vulpinus***

Use the dichotomous key to identify the scientific name of the organism represented below. [1]

55

Part C

Answer all questions in this part. [17]

Directions (56–68): Record your answers in the spaces provided in this examination booklet.

For Teacher Use Only

Base your answers to questions 56 and 57 on the information below and on your knowledge of biology.

Humans are changing the quality of the atmosphere and some of these changes may be harmful to the environment.

56 Identify *one* specific pollutant resulting from human activity that has contributed to changing the quality of the atmosphere. [1]

_____ 56

57 State *one* specific example of how the pollutant you identified in question 56 may be harmful to the environment. [1]

_____

_____ 57

58 In much of the northeastern United States, the populations of white-tailed deer have increased so much that they have become a problem because they eat crops, flowers, and shrubs. The elimination of the main predators of the deer and the lack of other natural enemies are often given as reasons for this population increase. Three possible methods of controlling the deer population are listed below.

A spread poisoned food in the habitat of the deer
B introduce a new predator of deer from another region
C introduce another animal species to compete with the deer for food

Choose *one* of these methods and write its letter in the space below. State how this method might have a *negative* impact, other than killing deer, on the local ecosystem. [1]

Method: _____

_____

_____ 58

Base your answers to questions 59 through 61 on the information below and on your knowledge of biology.

For Teacher Use Only

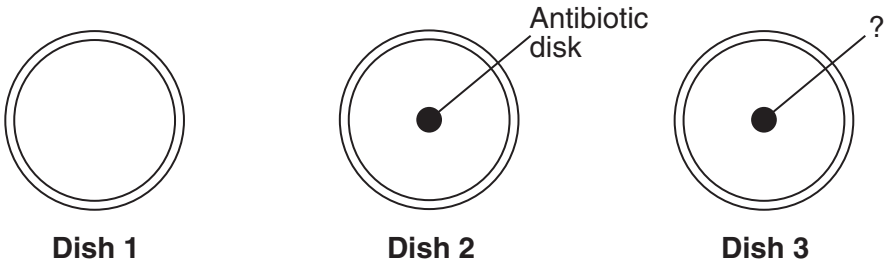

A researcher wanted to test the effectiveness of a new antibiotic on *Streptococcus pyrogenes*, the species of bacteria that causes strep throat. Bacteria were added to dish 1, dish 2, and dish 3. A disk soaked in the new antibiotic was then placed in dish 2. Dish 3 was set up as the control. The dishes are shown in the diagram below.

59 State *one* appropriate hypothesis for this experiment. [1]

_____

_____ 59

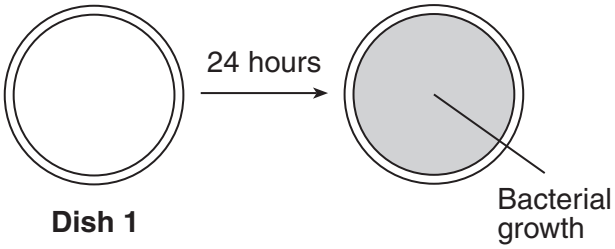

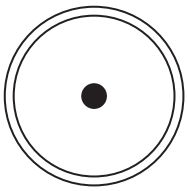

60 All three dishes were placed in an incubator at 37°C for 24 hours. The results for dish 1 are shown below.

Complete the diagram of dish 2 below to represent an example of experimental results that would support your hypothesis. Explain how your diagram supports your hypothesis. [1]

Dish 2 after 24 hours

_____

_____ 60

61 Describe how the disk in dish 3 should be prepared so it can serve as the control for this experiment. [1]

For Teacher Use Only

61

62 Cardinals are birds that do not migrate but spend the winter in New York State. Many people feed these birds sunflower seeds during the winter months. Explain how the starches present in the sunflower seeds help the cardinals to survive. In your answer, be sure to:

- identify the building blocks of starches [1]
- identify the process used to produce these building blocks [1]
- state *one* way cardinals use these building blocks to survive [1]

62

63 A child is born with a genetic disorder to parents who show no symptoms of the disorder. Explain the type of information a genetic counselor might provide to these parents. In your answer, be sure to:

- explain why the child exhibits symptoms of the genetic disorder even though the parents do *not* [1]
- identify *one* technique that can be used to detect a genetic disorder [1]
- identify *one* genetic disorder [1]

63

Base your answers to questions 64 and 65 on the passage below and on your knowledge of biology.

For Teacher Use Only

Scientists often use different species in the laboratory for research into human organ development. Zebra fish and mice have been used in this research. Both have internal organs that function in a manner similar to human organs.

Genetic engineering can be used to produce zebra fish and mice that have genes that result in problems with development. In order to analyze the genes involved in the formation of different organs, scientists would need to use thousands of mice over many years of study. It would also be difficult to watch the development of organs in the embryos of mice since this development takes place in the mother's uterus.

Scientists began to use zebra fish in the laboratory because they have several advantages over mice. They develop into adults in about 90 days and produce hundreds of offspring from one mating. The embryo is transparent and develops outside the body of the female. Scientists can actually see organs developing.

64 State *one* advantage of using the zebra fish as a research animal. [1]

_____

_____ 64

65 State *one disadvantage* of using mice for observing the early development of internal organs. [1]

_____

_____ 65

Base your answers to questions 66 through 68 on the information below and on your knowledge of biology.

For Teacher Use Only

A town located in New York State has a 500-acre piece of land available for development. The town board has to decide how to respond to two groups interested in the land.

Characteristics of the land:

— mostly trees with some grassland and several small streams

— a large lake which supports a great variety of fish and other wildlife

Two different groups are interested in developing the property:

Group *A* — a logging company that wants to use the trees for lumber

Group *B* — an environmental organization that wants to make it a park

66 State *one* benefit that implementing the group *A* proposal may provide for the town. [1]

_____

_____ 66

67 State *one* specific *negative* consequence of having group *A* develop the land. [1]

_____

_____ 67

68 State *one* specific positive consequence of implementing the proposal of group *B*. [1]

_____

_____ 68

_____

Part D

Answer all questions in this part. [13]

Directions (69–80): For those questions that are followed by four choices, circle the *number* of the choice that, of those given, best completes the statement or answers the question. For all other questions in this part, follow the directions given in the question and record your answers in the spaces provided.

For Teacher Use Only

Base your answers to questions 69 and 70 on the information below and on your knowledge of biology.

> A plant known as caltrop is found on one of the Galapagos Islands. The caltrop plant produces seeds with tough, spiny coats. There is a bird species, *Geospiza fortis*, that can crack the tough seed coat and eat the contents inside. On one part of the island where there are many of these birds, the caltrop plants produce fewer seeds and the coats of the seeds have longer and more numerous spines. On another part of the island where there are few of these birds, the plants produce more seeds and the seed coats have fewer, shorter spines.

69 Identify *one* variation the caltrop seeds have for survival. [1]

_____ 69

70 Identify *one* process that can result in adaptations. [1]

_____ 70

_____

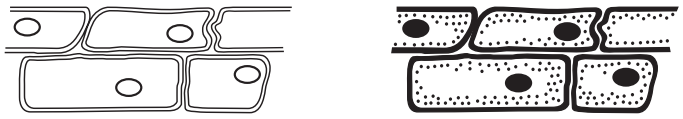

71 A student observes some cells with a compound light microscope as shown in view *A* below.

View A View B

What did the student most likely do to obtain view *B*?

(1) applied a biological stain to the slide

(2) applied distilled water to the slide

(3) used electrophoresis

(4) used a higher magnification 71

Base your answers to questions 72 and 73 on the information below and on your knowledge of biology.

For Teacher Use Only

Two students each design their own investigations to determine whether resting or exercising beforehand allows a person to squeeze a clothespin more times over a certain period of time.

Student *A* squeezes the clothespin as many times as he can after sitting quietly for two minutes. In the second trial he runs in place for two minutes and then squeezes the clothespin as many times as he can. He records the results of each trial in his data table.

Student *B* uses the same procedure as student *A*. She also asks that the other 25 boys and girls in her class carry out the same procedure and she records their data. She then calculates the average number of times that the clothespins had been squeezed without exercise and with exercise before the trials.

72 Based on the description given of the investigations, state *one* reason why student *B*'s investigation will give more reliable results than student *A*'s. [1]

_____

_____

72 ☐

73 Student *B* states that exercising before the second trial will always have the same effect on this type of muscular activity. Explain why the statement made by student *B* could be questioned. [1]

_____

_____

73 ☐

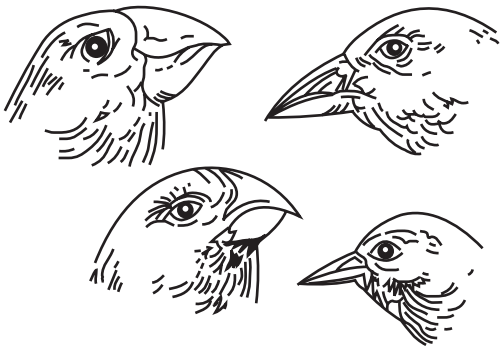

74 The diagram below shows four species of birds that evolved from an ancestral species that had a small, pointed beak. Today, all four species inhabit the same island.

Which statement best explains the variation in the beaks of these four species?

(1) Over time, an abundance of seeds for food led to increased similarities between the species.
(2) Over time, an abundance of seeds for food led to increased differences between the species.
(3) Competition for limited food resources led to selection for similar traits.
(4) Competition for limited food resources led to selection for different traits.

74

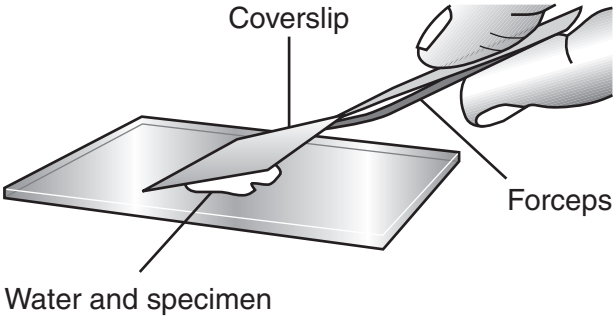

75 A laboratory technique is illustrated in the diagram below.

The technique of lowering the coverslip at an angle is used to

(1) make organelles more visible

(2) reduce the formation of air bubbles

(3) make the specimen transparent

(4) reduce the size of the specimen

75

For Teacher Use Only

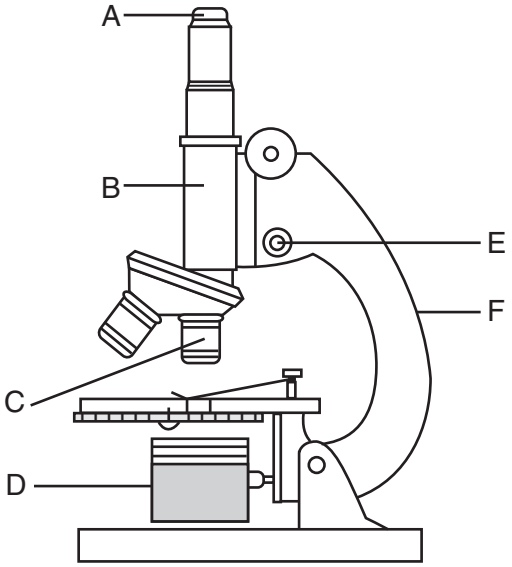

Base your answers to questions 76 through 78 on the diagram of a microscope below and on your knowledge of biology.

For Teacher Use Only

76 Information about which *two* lettered parts is needed in order to determine the total magnification of an object viewed with the microscope in the position shown? [1]

_____ and _____ 76

77 Which lettered part should be used to focus the image while using high power? [1]

_____ 77

78 State *two* ways the image seen through the microscope differs from the actual specimen being observed. [1]

_____ and _____ 78

_____

Base your answers to questions 79 and 80 on the information and chart below, which represents a portion of the mRNA codon chart and on your knowledge of biology.

For Teacher Use Only

AUU, AUC, AUA } ILE AUG } MET	ACU, ACC, ACA, ACG } THR	AAU, AAC } ASN AAA, AAG } LYS	AGU, AGC } SER AGA, AGG } ARG

Researchers studying plants in the rain forest have discovered a new species of plant. A fragment of DNA is cut from a chromosome in this plant. The base sequence of the cut DNA fragment is represented below.

DNA base sequence: T A C T T A T C A T A G

79 Complete the chart below to show the mRNA codons and amino acids coded for by the DNA base sequence. [2]

DNA base sequence	T A C	T T A	T C A	T A G
mRNA codons	_____	_____	_____	_____
Amino acids	_____	_____	_____	_____

79 ☐

80 State *one* reason why the researchers would be interested in finding new plant species in rain forests. [1]

_____

_____

80 ☐

Tear Here

The University of the State of New York

REGENTS HIGH SCHOOL EXAMINATION

LIVING ENVIRONMENT

Tuesday, January 26, 2010 — 9:15 a.m. to 12:15 p.m., only

ANSWER SHEET

Student ..... Sex: ☐ Female ☐ Male

Teacher .....

School ..... Grade .....

Part	Maximum Score	Student's Score
A	30	
B–1	12	
B–2	13	
C	17	
D	13	
Total Raw Score (maximum Raw Score: 85)		
Final Score (from conversion chart)		

Raters' Initials

Rater 1 ..... **Rater 2** .....

Record your answers to Part A and Part B–1 on this answer sheet.

Part A

1	11	21 .....
2	12	22 .....
3	13	23 .....
4	14	24 .....
5	15	25 .....
6	16	26 .....
7	17	27 .....
8	18	28 .....
9	19	29 .....
10	20	30 .....

Part A Score

Part B–1

31	37 .....
32	38 .....
33	39 .....
34	40 .....
35	41 .....
36	42 .....

Part B–1 Score

Tear Here

The declaration below must be signed when you have completed the examination.

I do hereby affirm, at the close of this examination, that I had no unlawful knowledge of the questions or answers prior to the examination and that I have neither given nor received assistance in answering any of the questions during the examination.

Signature

LIVING ENVIRONMENT

Tear Here

Tear Here

LIVING ENVIRONMENT